Name: _____ Datum: _____

1 Spiegel die Figuren an der vorgegebenen Spiegelachse.

a)

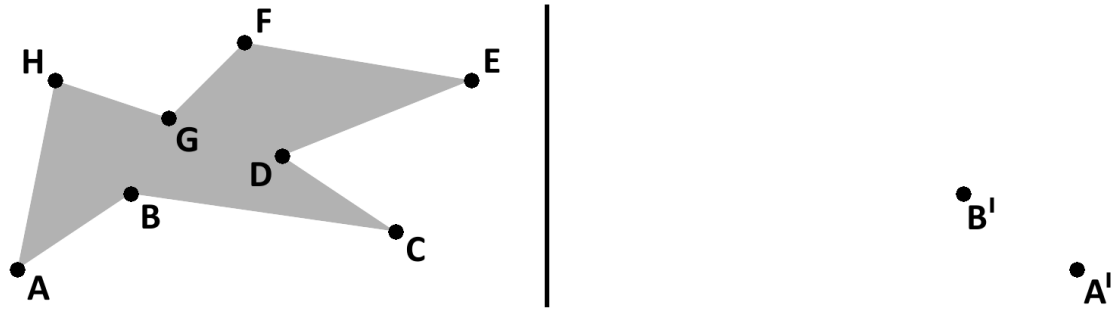

b)

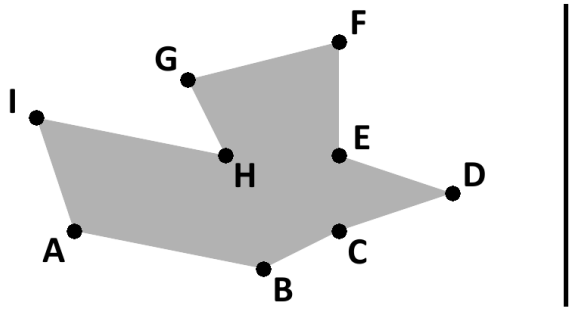

c)

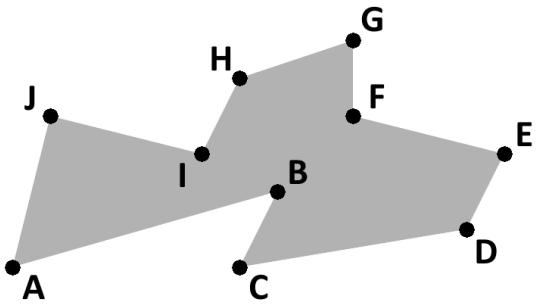

d)

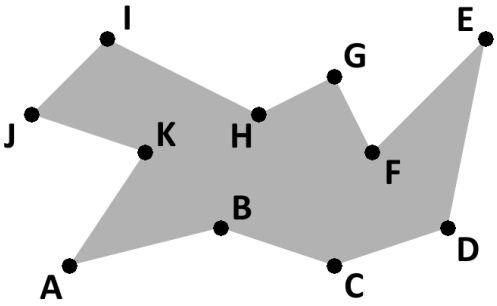